CH 101 Fall 2018
Discussion #4
Chapter 3 and 4, Mahaffy, 2e

TF's name:_____ Student name_____Discussion Time_____

1.

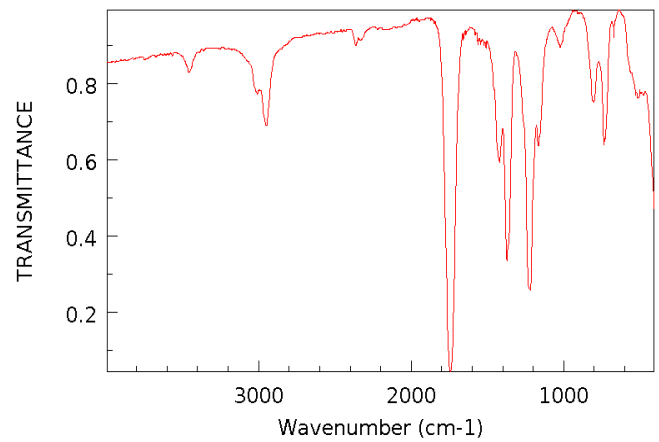

IR theory questions:
   a. In the IR spectrum the detector records light that (circle the best answer):
      - *Interacts with the sample.*
      - *Does not interact with the sample.*
      - *Need more information*

   b. From the IR spectrum to the right, at what wavenumber is the most light absorbed by the sample?

   c. How do you know that light is absorbed and not emitted?

2.

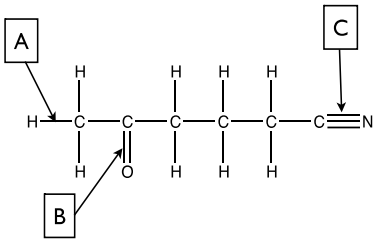

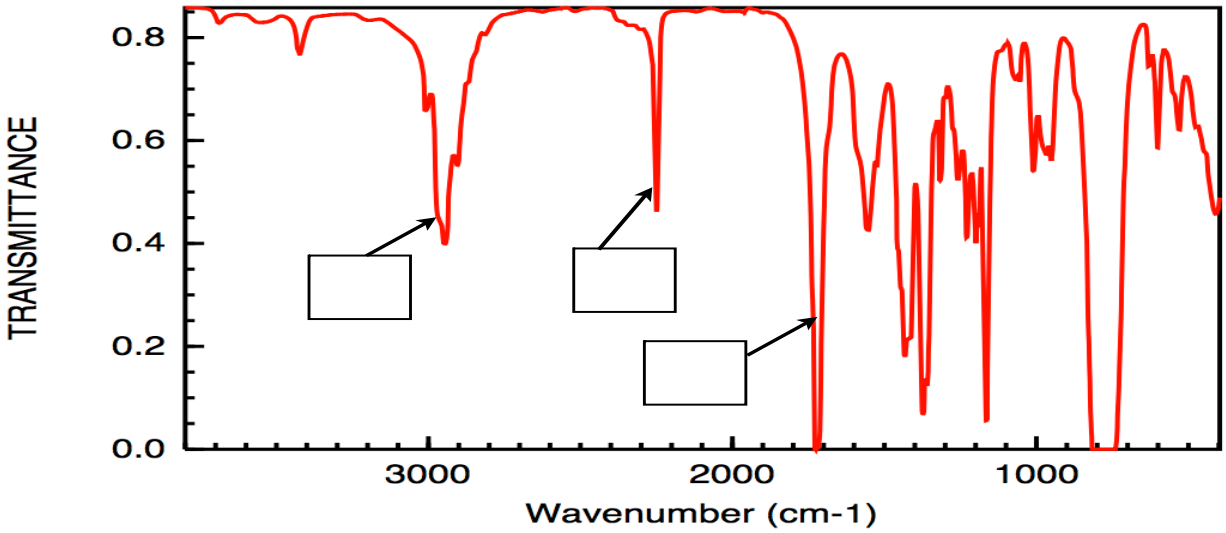

Keeping in mind, that $\nu \approx \sqrt{\frac{k}{m}}$ where $k$ represents the strength of the bond and $m$ represent mass.
   a. Match the labeled bonds to the corresponding band in the infrared spectrum.

   b. Calculate, to one significant figure, the frequency, in Hz, and wavelength in (nm) of light resonant at location A.

3. Match the structures of the following molecules with their corresponding infrared spectra. Circle the feature in the spectrum you used to make the assignment of the structure.

A) Propanol

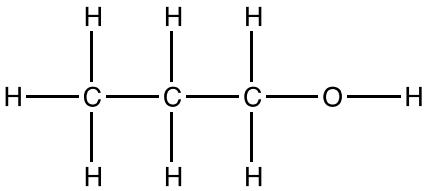

B) Propionitrile

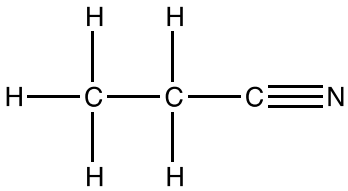

C) 1-Propanal

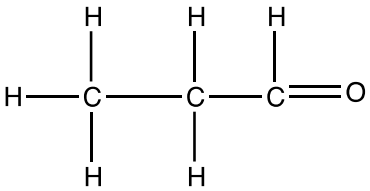

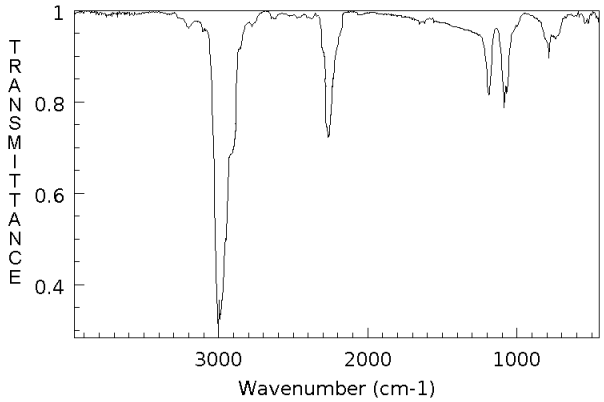


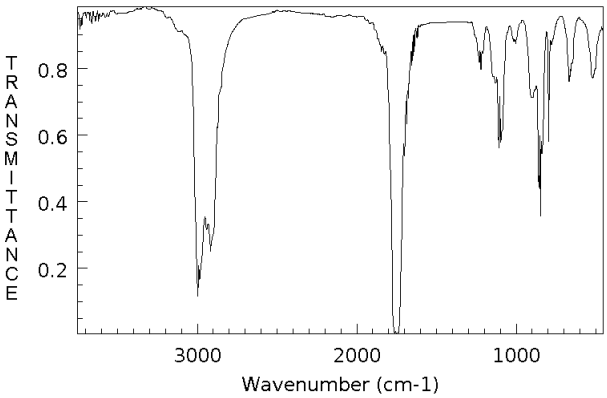


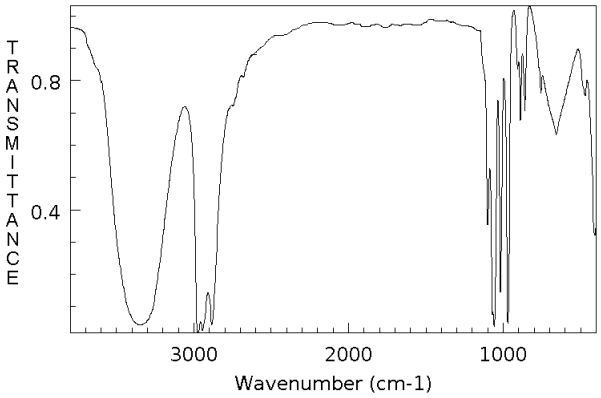


4. Arrange the following in order of increasing energy:
   a. Blue light
   b. Red light
   c. X-rays
   d. An C-H stretch from problem 3
   e. An O-H stretch from problem 3

5.

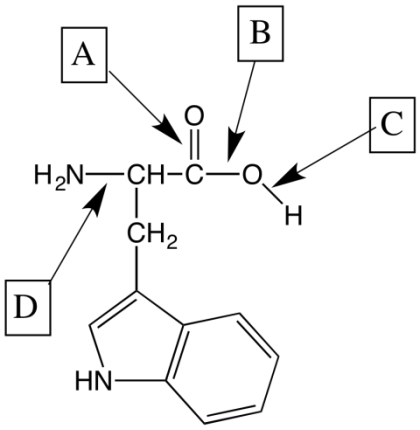

Tryptophan (depicted right) is an amino acid that, although it is not synthesized in humans, is an essential amino acid and is required for the production of serotonin. Consider the four bonds (indicated by arrows labeled A, B, C, and D) selected in the figure when answering the following questions.

   a. Arrange the bonds A, B, and C, in order of increasing fundamental IR stretching frequency.

   b. Laser light has a single frequency. A laser is used to excite the bond B stretch. If the same laser is used, how much light will be absorbed by bond D? (Circle only one of the choices below)

| Less light \| The same amount of light \| More light \| No light will be absorbed |
|---|

6. Circle T or F according to whether each of the following statements about atmospheric warming is true of false. (Mahaffy, 2e; Chapter 4)

   T / F A major source of warming is the absorption of sunlight by greenhouse gases.

   T / F A major source of warming is IR light in the 3500 $cm^{-1}$ region.

   T / F The primary source of warming is absorption of IR light by the major atmospheric gases $O_2$ and $N_2$.

   T / F The primary source of warming is absorption of IR light given off by Earth.

   T / F Water vapor is a major contributor to atmospheric warming.

7. "Visible light" refers to the part of the electromagnetic spectrum that a typical human eye will respond to: 390 to 780 nm. What is the highest frequency (in Hz) light that the typical human eye can detect? What will be the corresponding wave number (in $cm^{-1}$)?

8. Spectroscopists use isotopes to help identify molecules. Frequently, hydrogen atoms ($^1H$) are replaced by deuterium atoms ($^2H$). The $^1H$–O stretch absorbs infrared light of 3600 $cm^{-1}$. Assuming that the strength of the bond remains the same, circle the appropriate relationship in the parentheses for the statements below.

   a. The frequency of the light absorbed by the $^1H$-O stretch is (*greater than / less than / equal to*) the frequency of the light absorbed by the $^2H$-O stretch.

   b. The wavelength of the light absorbed by the $^1H$-O stretch is (*greater than / less than / equal to*) the wavelength of light absorbed by the $^2H$-O stretch.

9. Use dimensional analysis to answer the following question. In recent years the concentration of carbon dioxide, $CO_2$, in the atmosphere has increased from 309 to 397 ppm (parts per million). For $CO_2$, 1 ppm is equal to 2 mg of $CO_2$ per cubic centimeter, $cm^3$. Express the change in concentration of carbon dioxide in the air as molecules of $CO_2$ per $cm^3$.

10. Atmospheric levels of $CO_2$ increased by 40 ppm (40/364 x 100% = 10.9% $CO_2$ 1997: 364 ppm → 2016: 404 ppm). Consider that 40 ppm is equivalent to 40 μmol of $CO_2$ per 1 mol air. If atmosphere is $5.2 \times 10^{18}$ kg and air is composed of 80% $N_2$ and 20% $O_2$ how many kg of $CO_2$ were added to atmosphere since 1997? ( Hint: first find the molar mass of atmosphere).

11. A newspaper article about the danger of global warming from the accumulation of greenhouse gases such as carbon dioxide states that "reducing driving your car by 40 miles a week would prevent release of over 2000 pounds of $CO_2$ per year into the atmosphere." To decide if this is a reasonable statement, calculate the reduction in the number of pounds of $CO_2$ a car would release in a year if its use was decreased by 40.0 miles per week. In your calculations, assume that gasoline is isooctane ($C_8H_{18}$) and that it is burned completely to $CO_2$ and $H_2O$ in the engine of your car. Also assume that the car averages 21.8 miles per gallon and that the density of isooctane is 0.692 g $cm^{-3}$.

$$2\ C_8H_{18} + 25\ O_2 \longrightarrow 16\ CO_2 + 18\ H_2O$$

12.

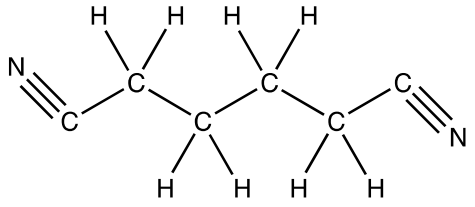

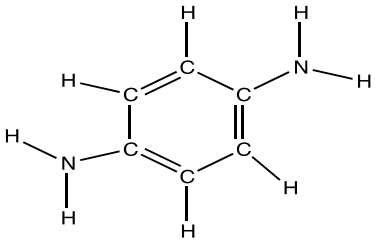

Below is the structure of two molecules, hexanediamine (left) and 1,4 benzediamine (right) each of which have the formula $C_6H_8N_2$. Would you use IR or mass spectrometry to identify these species? Justify your response. Check your answers by using the IR (choose the gas phase spectrum) and mass spectrum of the two compounds provided by NIST:
    a. Hexanediamine: http://webbook.nist.gov/cgi/cbook.cgi?ID=C111693&Units=SI
    b. 1,4 benzediamine: http://webbook.nist.gov/cgi/cbook.cgi?ID=C106503&Units=SI

13. Consider two waves of light, light wave "A" with wavelength of 1200 nm and light wave "B" with wavelength 700 nm. Circle all the appropriate relationships in the parentheses for the five statements below. (Keep in mind that $\nu \approx \sqrt{\frac{k}{m}}$ where $k$ represents the strength of the bond and $m$ represent mass.)
    i. The speed of light wave "A" is ( *greater than / less than / equal to* ) the speed of light wave "B".
    ii. The wavenumber of light wave "A" is ( *greater than / less than / equal to* ) the wavenumber of light wave "B".
    iii. The frequency of light wave "A" is ( *greater than / less than / equal to* ) the frequency of light wave "B".
    iv. Assuming the same atom masses, light wave "A" will match the frequency of bonds that are ( *stronger than / weaker than / the same strength as* ) the bonds that match the frequency of light wave "B".
    v. Assuming the same bond strength, light wave "A" will match the frequency of bonds that contain atoms that are ( *heavier / lighter* ) than the bonds that match the frequency of light wave "B".

## Numerical Answers:

1.
    a. Does not interact with sample
    b. $\approx 1750\ \text{cm}^{-1}$
    c. Transmittance decreases indicating the sample is absorbing light.
2.
    a. Peaks at 3000 $\text{cm}^{-1}$ = A
       Peaks at 2300 $\text{cm}^{-1}$ = C
       Peaks at 1700 $\text{cm}^{-1}$ = B
    b. $9 \times 10^{13}$ Hz; $3\times10^{3}$ nm
3.
    Top R: 1-propanal; C=O stretch at 1750 $\text{cm}^{-1}$
    Top L: Propionitrile; C≡N stretch at 2300 $\text{cm}^{-1}$
    Bottom: Propanol; O—H stretch at 3600-3200 $\text{cm}^{-1}$
4. D < E < B < A < C
5.
    a. B < D < A < C
    b. No light will be absorbed
6. False, False, False, True, True

7. $7.7 \times 10^{14}$ Hz, $2.6 \times 10^{4}\ \text{cm}^{-1}$

8.
    a. Greater than
    b. Less than
9. $2.4 \times 10^{21}\ \frac{\text{molecules of } CO_2}{\text{cm}^3}$
10. $3 \times 10^{14}$ kg of $CO_2$
11. ~1700 lbs. – False
12. IR:
    a. N≡C would show hexanediamine
    b. N—H would show 1,4-benzediamine (as well as C=C)
13.
    i. equal to
    ii. less than
    iii. less than
    iv. weaker than
    v. heavier

**In preparation for next week** Mahaffy, 2e, chapter 5**:**

1. Consider a reaction where two reactants (A and B) become two products (C and D). Using the three experimental observations below determine the stoichiometric coefficients and put them in the spaces below.

$$\_\_ A + \_\_ B \rightarrow \_\_ C + \_\_ D$$

Experiment 1: If 4 moles of A react with excess B, then 2 moles of C are formed.

Experiment 2: When 12 moles of B are completely used up, 6 moles of A are used.

Experiment 3: When 4 moles of B react with excess A, 1 mole of D is formed.

2. A mixture of 152 g of $CS_2$ and 67.2 L of $Cl_2$ is passed through a hot reaction tube, where the following reaction takes place. Note: 1.00 mole of any gas occupies 22.4 L.

   a. Balance the chemical reaction: $CS_2(g) + Cl_2(g) \rightarrow CCl_4(l) + S_2Cl_2(l)$

   b. How many grams of the non-limiting reagent is left in excess to one significant figure?

   c. How many grams of $CCl_4$ can be made?

   d. You did an experiment and you made 119g grams of $CCl_4(l)$, what is the percentage yield?

3. Sodium hydroxide reacts with carbon dioxide as follows; suppose 400. g of NaOH is allowed to react with 308. g of $CO_2(g)$. Hint: always check if reaction is balanced.

$$NaOH(s) + CO_2(g) \rightarrow Na_2CO_3(s) + H_2O(l)$$

   a. What is the limiting reactant?

   b. What mass of sodium carbonate can be produced?

   c. What mass of excess reactant remains after the limiting reactant has been consumed completely?

**Numerical Answers:**

1. $2 A + 4 B \rightarrow 1 C + 1 D$
2. 
   a. $CS_2(g) + 3 Cl_2(g) \rightarrow CCl_4(l) + S_2Cl_2 (l)$
   b. 80 g $CS_2$
   c. 154 g $CCl_4$
   d. 77.3%
3. 
   a. NaOH is limiting
   b. 530. g $Na_2CO_3$
   c. 88.0 g $CO_2$ excess