 Copyright © 2018 Dan Dill dan@bu.edu

[TP] For an hypothetical class, 75 students weigh 100 lbs, 100 students weigh 150 lbs, 50 students weigh 200 lbs. Roughly (guesstimate), what will the average weight be?

25% 1. Less than 100
25% 2. Between 100 and 150
25% 3. Between 150 and 200
25% 4. Greater than 200

BOSTON UNIVERSITY 1

Lecture 3 CH101 A1 (MWF 9:05 am)

Monday, September 10, 2017

For today …

- Continue: Isotopes → atomic weight

Next lecture: Complete isotopes and the mole. Begin ch3: Naming things; molecular mass spectra

Representative questions: 3.17, 3.18c, 3.19c, 3.23, 3.24, 3.49, 3.51, 3.55

To memorize: Tables 3.2 and 3.4; Figures 3.7 and 3.8 (see Handouts tab)

BOSTON UNIVERSITY

 Copyright © 2018 Dan Dill dan@bu.edu

Mass spectrometer "weighs" atoms

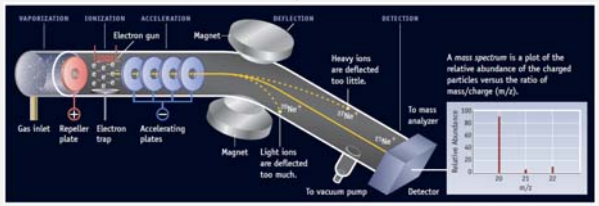

Strip away an electron, accelerate positive ions, and then deflect them in a magnetic field.

Less deflection, heavier mass

Neon has three "isotopes": ^{20}Ne, ^{21}Ne, and ^{22}Ne

Relative peak heights → isotopic abundance

BOSTON UNIVERSITY 5

 Copyright © 2018 Dan Dill dan@bu.edu

Average mass of CH101 students?

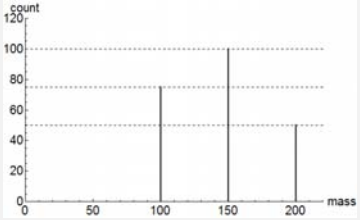

75 students weigh 100 lbs

100 students weigh 150 lbs

50 students weigh 200 lbs

Sketch the "mass spectrum" of the class, using just counts for the vertical axis

BOSTON UNIVERSITY 6

Copyright © 2018 Dan Dill dan@bu.edu

 Copyright © 2018 Dan Dill dan@bu.edu

[TP] For our hypothetical class,
75 students weigh 100 lbs,
100 students weigh 150 lbs,
50 students weigh 200 lbs.
Based on your "mass spectrum" sketch, roughly (guesstimate), what will the average be?

0% 1. Less than 100
0% 2. Between 100 and 150
0% 3. Between 150 and 200
0% 4. Greater than 200

BOSTON UNIVERSITY 7

 Copyright © 2018 Dan Dill dan@bu.edu

Average mass of CH101 students?

75 students weigh 100 lbs

100 students weigh 150 lbs

50 students weigh 200 lbs

What is the expression for the fraction of students with mass 150 lbs, f_{150}?

$f_{150} = \ldots$

BOSTON UNIVERSITY 8

 Copyright © 2018 Dan Dill dan@bu.edu

Average mass of CH101 students?

75 students weigh 100 lbs

100 students weigh 150 lbs

50 students weigh 200 lbs

In terms of the fractions f_{100}, f_{150}, and f_{200}, write the expression that evaluates to the exact average.

BOSTON UNIVERSITY 9

 Copyright © 2018 Dan Dill dan@bu.edu

Average mass of CH101 students?

In terms of the fractions f_{100}, f_{150}, and f_{200}, write the expression that evaluates to the exact average.

$$\text{total mass} = 75 \times 100 \text{ lbs} + 100 \times 150 \text{ lbs} + 50 \times 200 \text{ lbs}$$

$$\text{average mass} = \frac{\text{total mass}}{\text{students}} = \frac{75 \times 100 \text{ lb} + 100 \times 150 \text{ lbs} + 50 \times 200 \text{ lbs}}{75 + 100 + 50}$$

$$= \frac{75}{225} \times 100 \text{ lbs} + \frac{100}{225} \times 150 \text{ lbs} + \frac{50}{225} \times 200 \text{ lbs}$$

$$= f_{100} \times 100 \text{ lbs} + f_{150} \times 150 \text{ lbs} + f_{200} \times 200 \text{ lbs}$$

BOSTON UNIVERSITY 10

 Copyright © 2018 Dan Dill dan@bu.edu

[TP] For our hypothetical class, average weight of a CH101 student is 144 lbs. Which of the following statements is true for this class?

0% 1. The weight of each student is 144 lbs
0% 2. No student weighs 144 lbs
0% 3. Neither of the statements is true.

BOSTON UNIVERSITY

11

Copyright © 2018 Dan Dill dan@bu.edu